Count the number of squares.

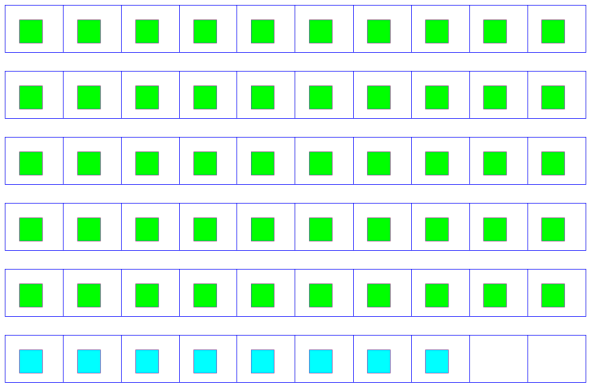

Count the number of octagons.

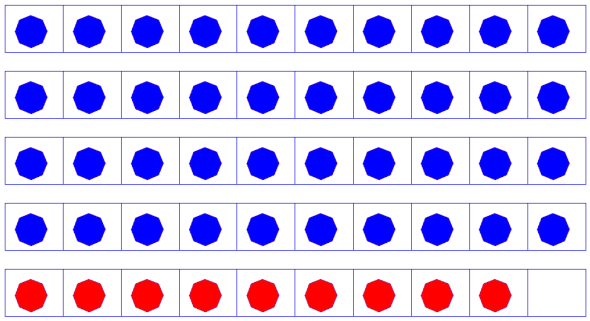

Count the number of octagons.

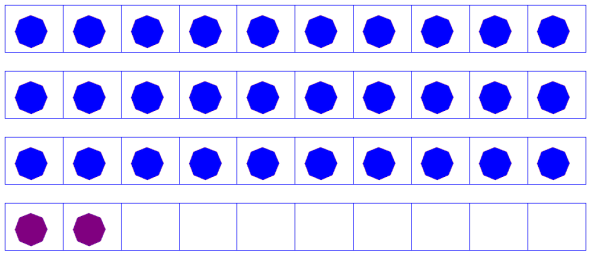

Count the number of octagons.

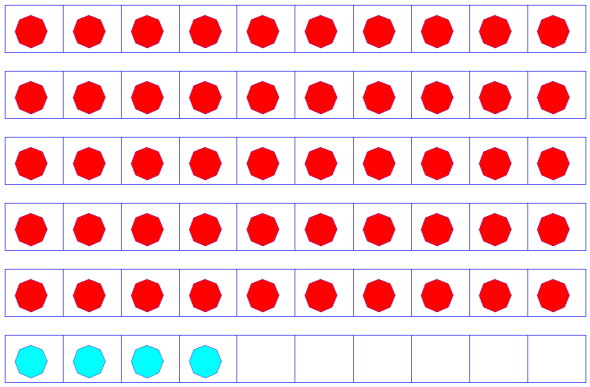

Count the number of octagons.

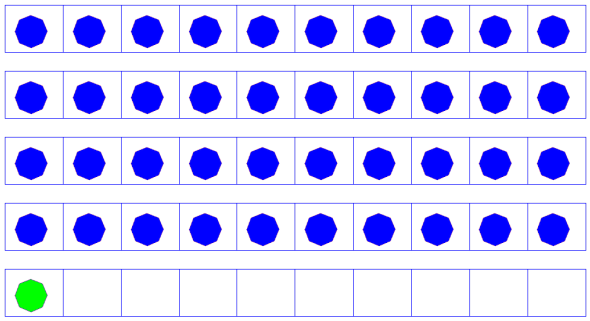

Count the number of circles.

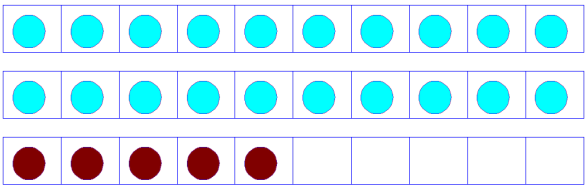

Count the number of circles.

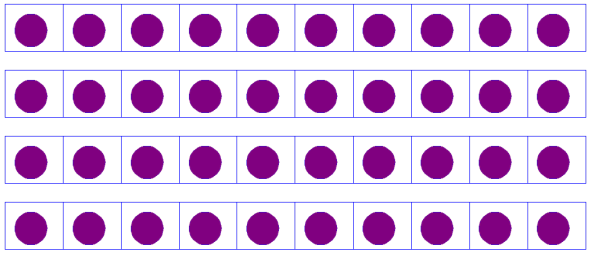

Count the number of triangles.

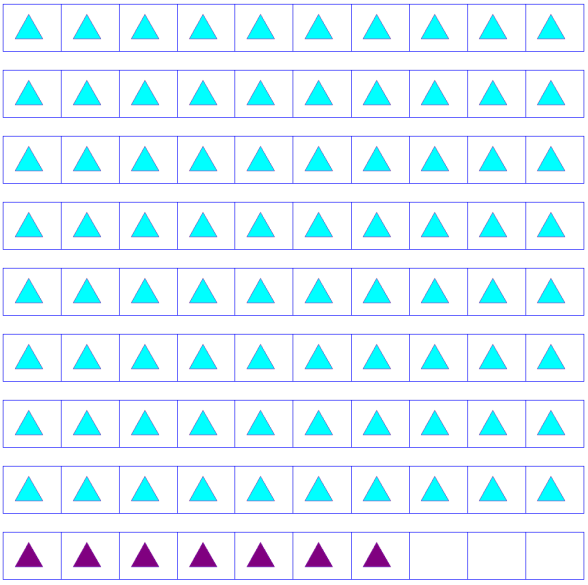

Count the number of pentagons.

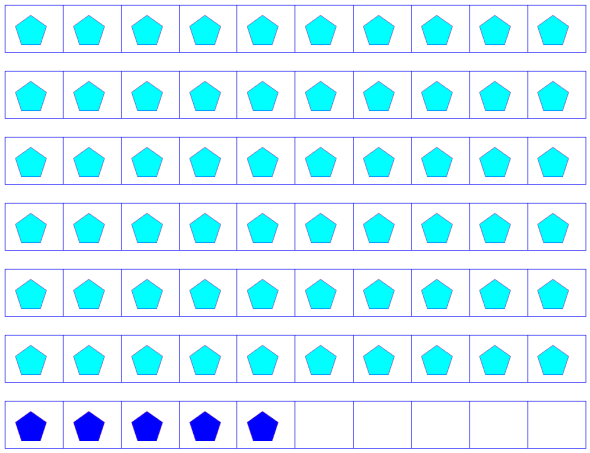

Count the number of pentagons.

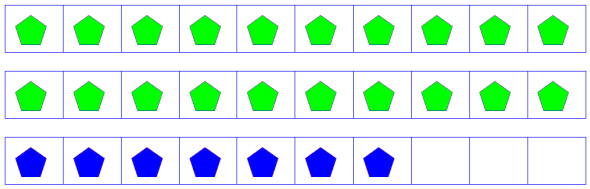

Count the number of squares.

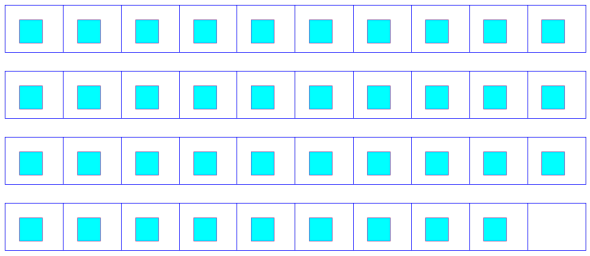

Count the number of circles.

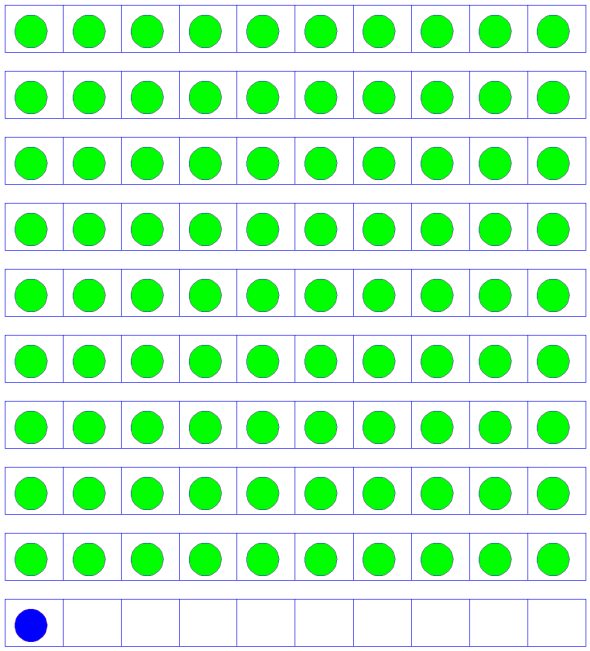

Count the number of circles.

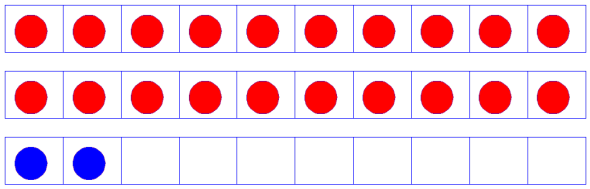

Count the number of triangles.

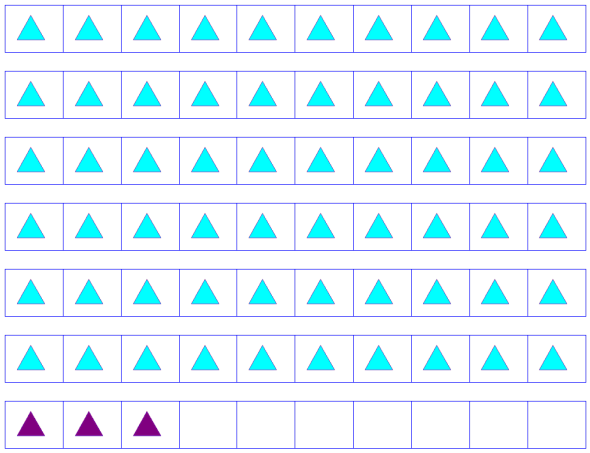

Count the number of squares.

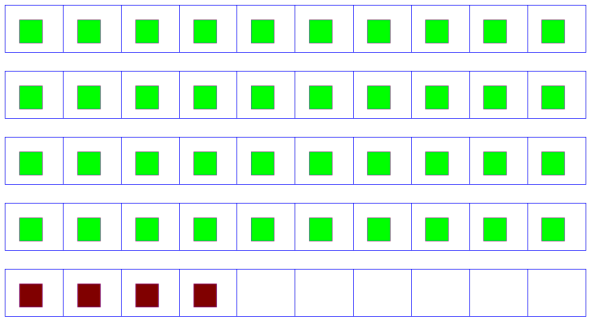

Count the number of squares.

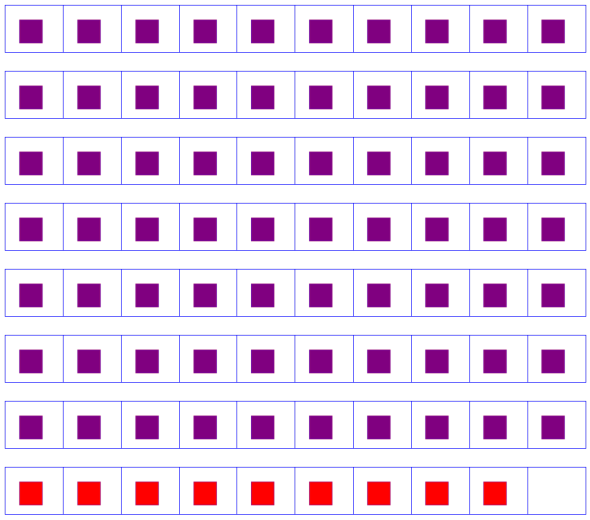

Count the number of circles.

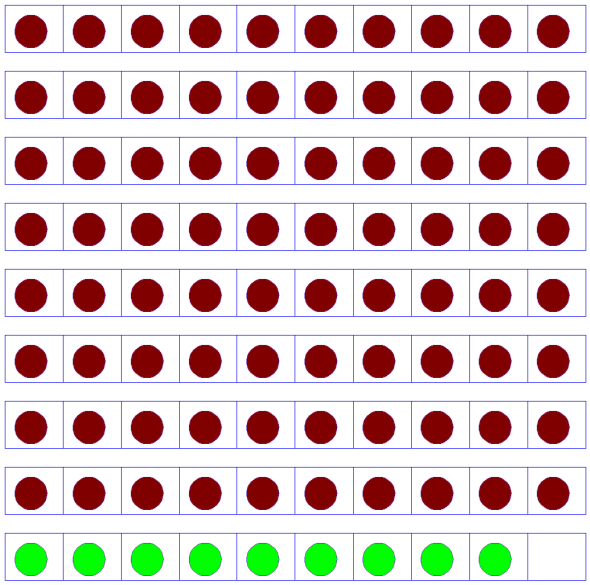

Count the number of octagons.

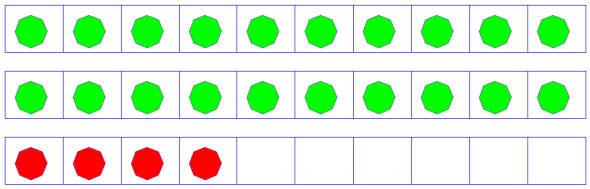

Count the number of pentagons.

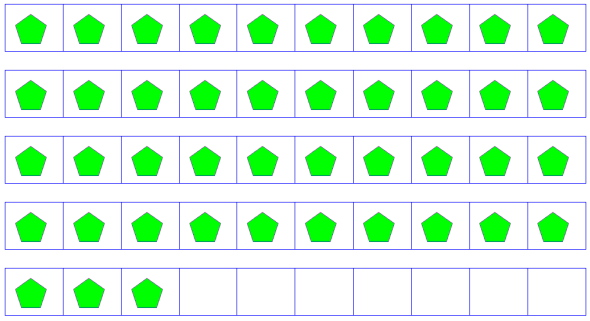

Count the number of triangles.

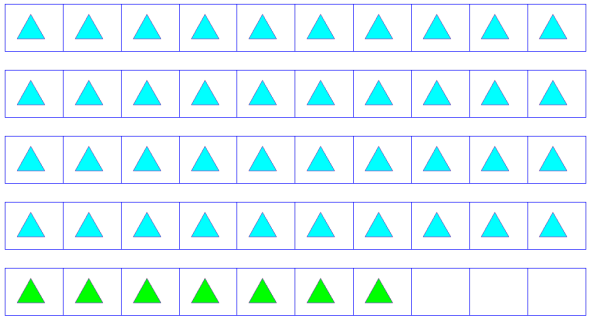

Count the number of octagons.

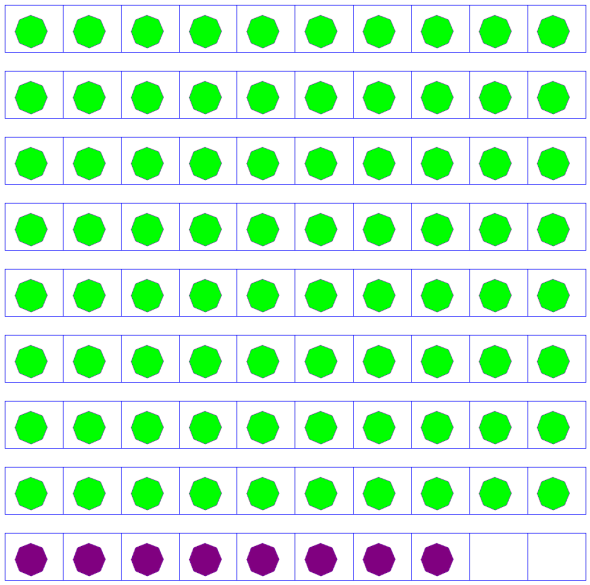

Count the number of pentagons.

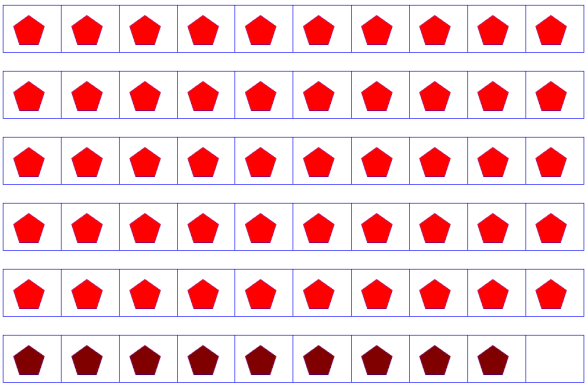

Count the number of squares.

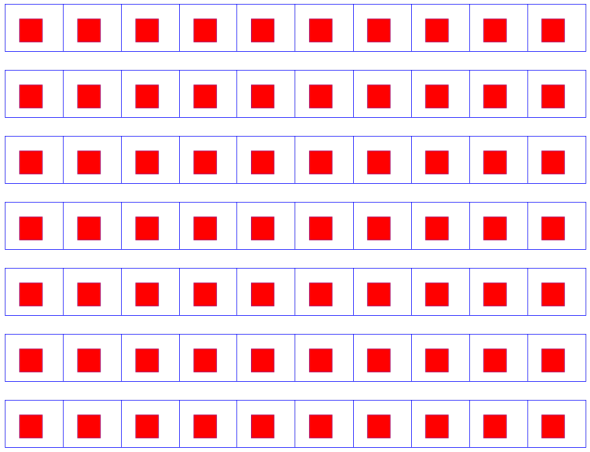

Count the number of pentagons.

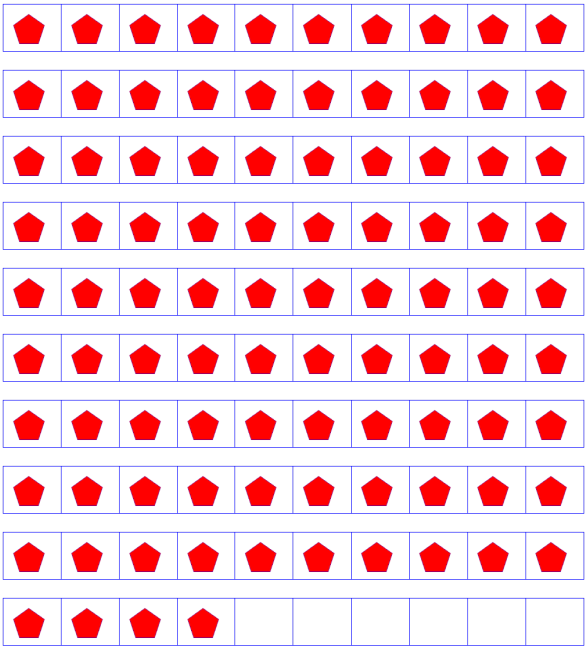

Count the number of triangles.

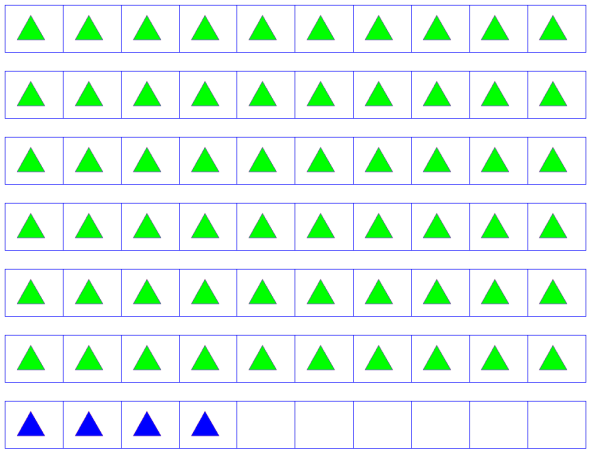

Count the number of pentagons.

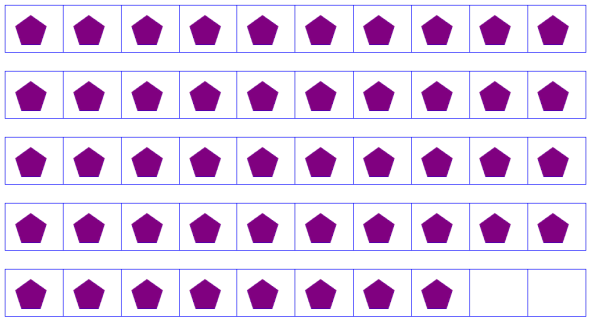

Count the number of pentagons.

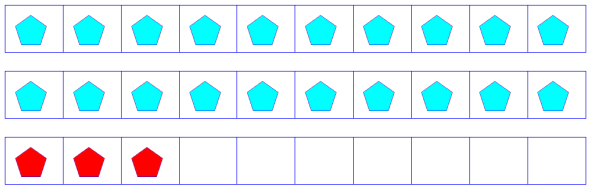

Count the number of octagons.

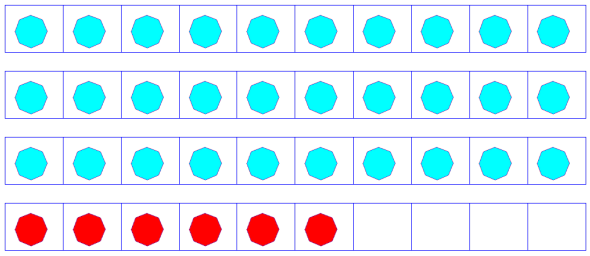

Count the number of circles.

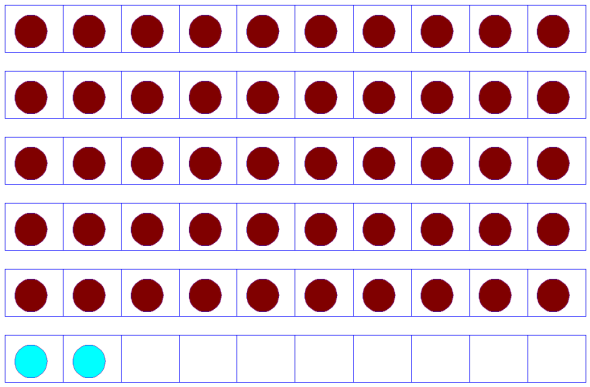

Count the number of squares.

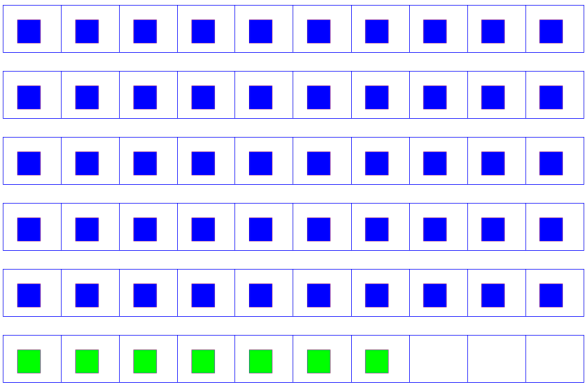

Count the number of triangles.

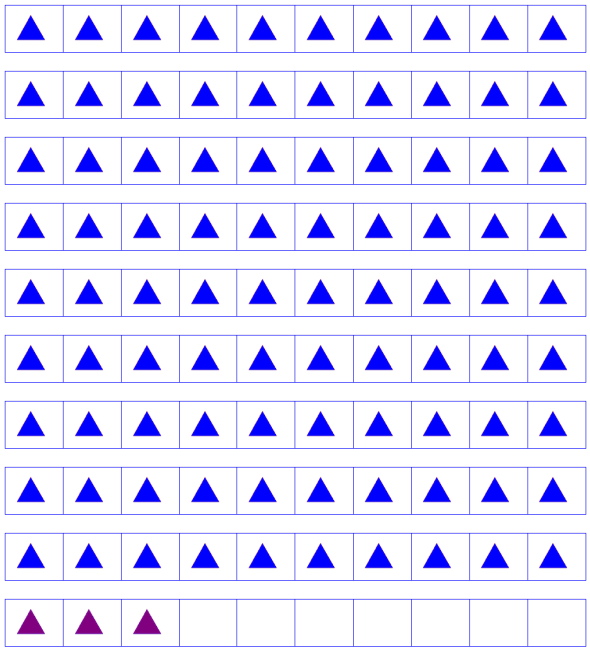

Count the number of squares.

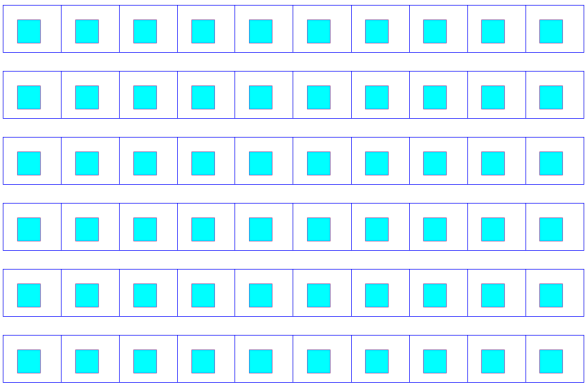

Count the number of triangles.

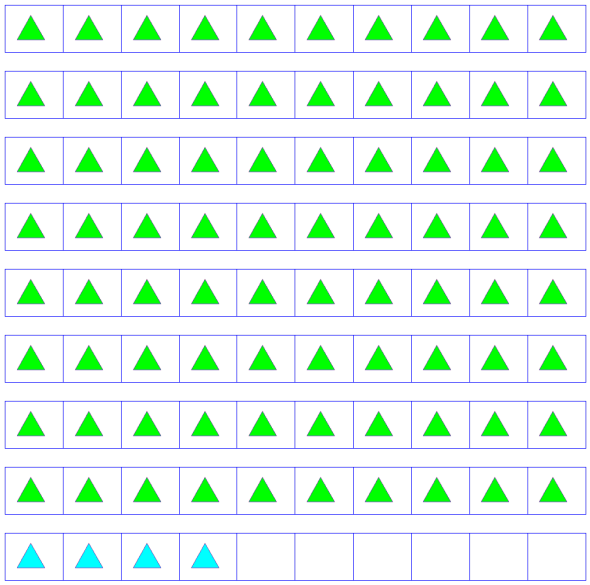

Count the number of pentagons.

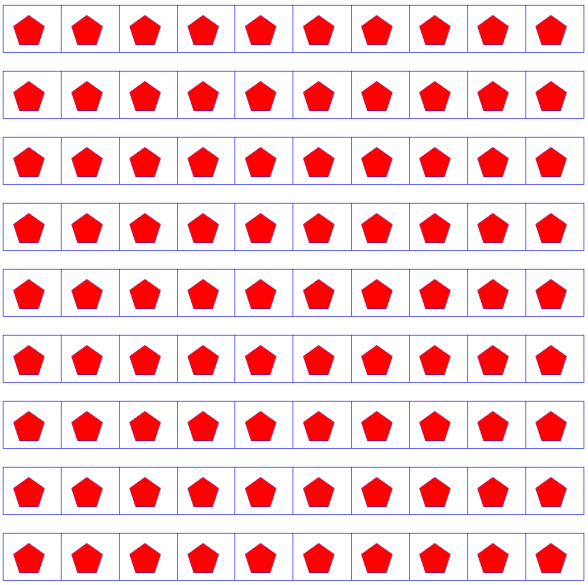

Count the number of triangles.

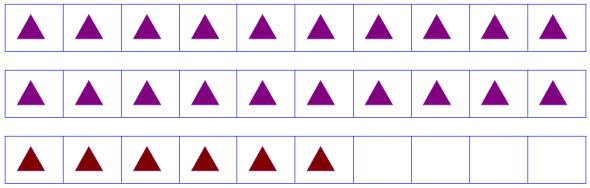

Count the number of triangles.

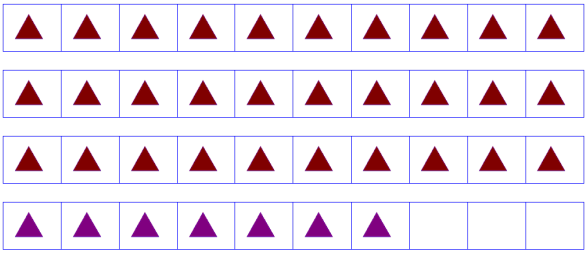

Count the number of squares.

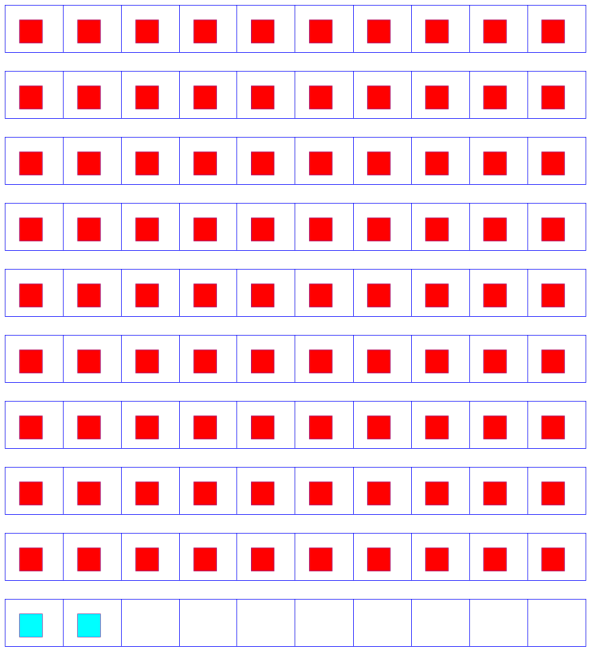

Count the number of octagons.

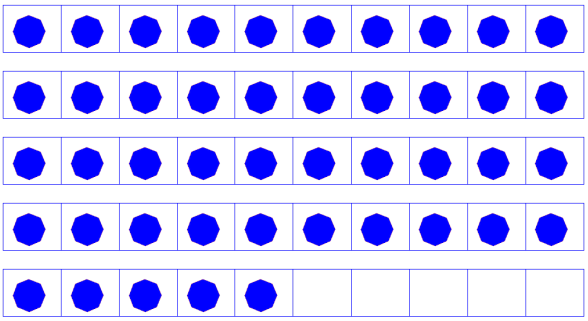

Count the number of circles.

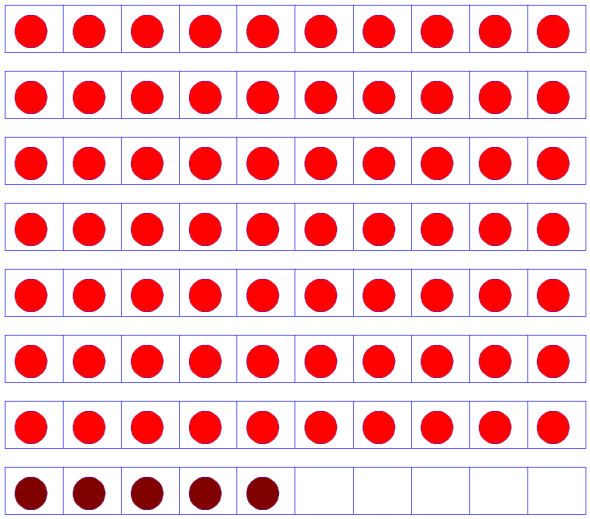

Count the number of circles.

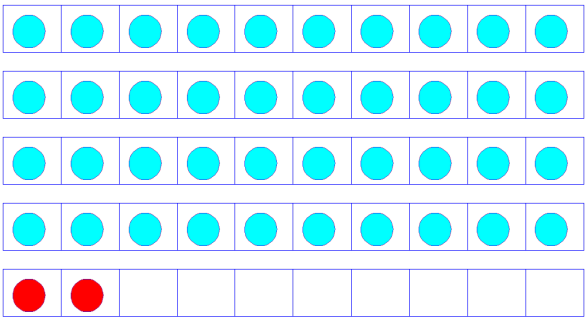