Fill the missing part to complete the subtraction.

☐ -7 =1

Fill the missing part to complete the subtraction.

☐ -6 =4

Fill the missing part to complete the subtraction.

2- ☐ =1

Fill the missing part to complete the subtraction.

6- ☐ =3

Fill the missing part to complete the subtraction.

9- ☐ =8

Fill the missing part to complete the subtraction.

4- ☐ =3

Fill the missing part to complete the subtraction.

6- ☐ =2

Fill the missing part to complete the subtraction.

5- ☐ =4

Fill the missing part to complete the subtraction.

10- ☐ =9

Fill the missing part to complete the subtraction.

9- ☐ =0

Fill the missing part to complete the subtraction.

☐ -4 =3

Fill the missing part to complete the subtraction.

8- ☐ =3

Fill the missing part to complete the subtraction.

☐ -1 =3

Fill the missing part to complete the subtraction.

3- ☐ =3

Fill the missing part to complete the subtraction.

2- ☐ =2

Fill the missing part to complete the subtraction.

7- ☐ =7

Fill the missing part to complete the subtraction.

3- ☐ =1

Fill the missing part to complete the subtraction.

5- ☐ =4

Fill the missing part to complete the subtraction.

☐ -3 =2

Fill the missing part to complete the subtraction.

☐ -1 =5